Name:

Class:

Date:

Teacher:

Subtraction

Cross out the correct number of circles to solve each subtraction.

KIDPID.COM

5 - 2 = _____	○ ○ ○ ○ ○
3 - 2 = _____	○ ○ ○
4 - 1 = _____	○ ○ ○ ○
3 - 1 = _____	○ ○ ○
5 - 1 = _____	○ ○ ○ ○ ○
4 - 2 = _____	○ ○ ○ ○

For personal and educational use only.
Copyright © K4 Media & Technologies LLP

Name:

Class:

Date:

Teacher:

Subtraction

Cross out the correct number of circles to solve each subtraction.

KIDPID.COM

5 - 3 = _____	○ ○ ○ ○ ○
1 - 1 = _____	○
2 - 1 = _____	○ ○
4 - 3 = _____	○ ○ ○ ○
5 - 4 = _____	○ ○ ○ ○ ○
2 - 2 = _____	○ ○

For personal and educational use only.
Copyright © K4 Media & Technologies LLP