Name:

Section:

Date:

Teacher:

Creating Group of 10

Draw loops around set of 10 blocks. Redraw the blocks as set of ten. Write the number.

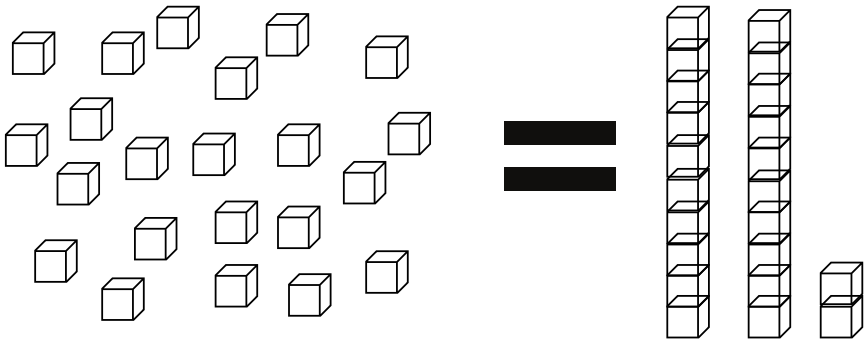

= 22

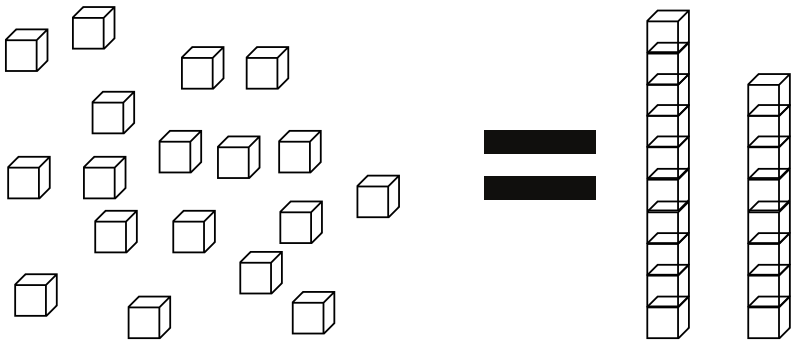

= 18

KIDPID.COM

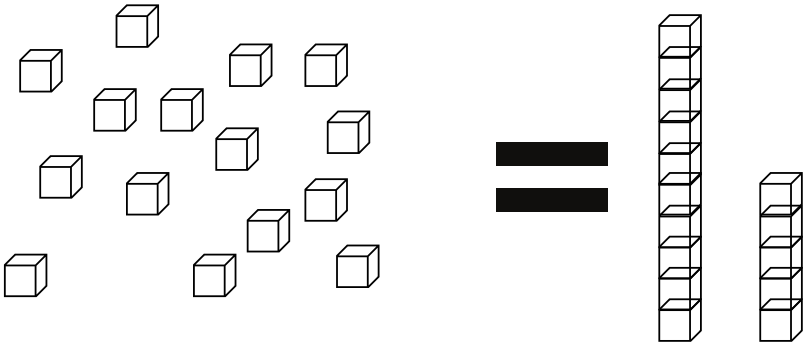

= 15

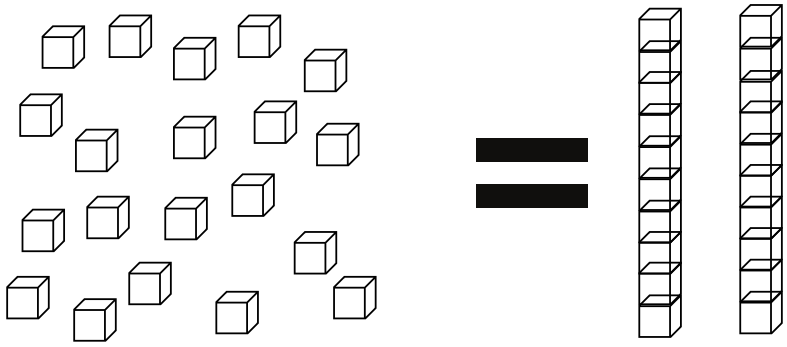

= 20

For personal and educational use only.
Copyright © K4 Media & Technologies LLP

Name:

Section:

Date:

Teacher:

Creating Group of 10

Draw loops around set of 10 blocks. Redraw the blocks as set of ten. Write the number.

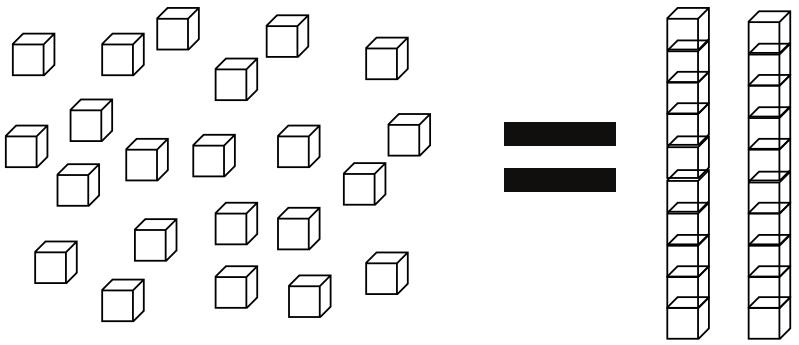

= 20

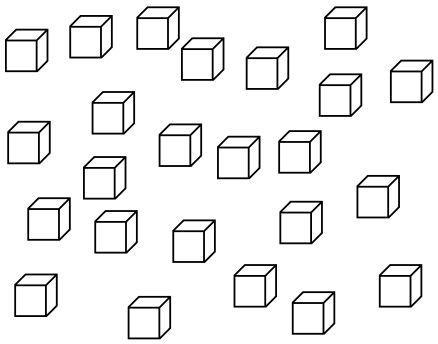

=

=

KIDPID.COM

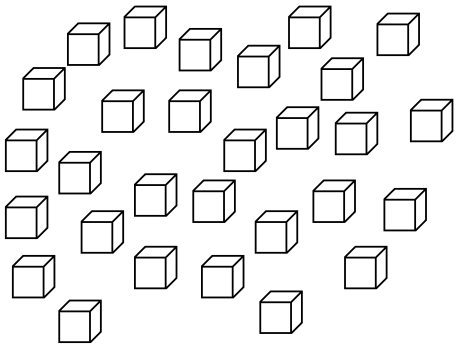

=

=

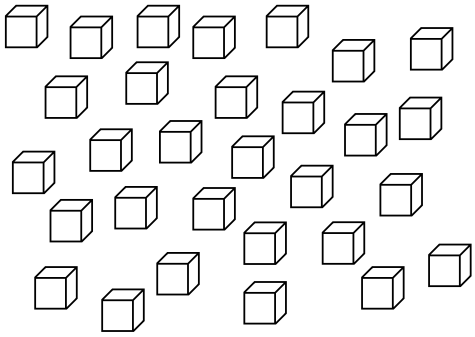

=

=

For personal and educational use only.
Copyright © K4 Media & Technologies LLP

Name:

Section:

Date:

Teacher:

Creating Group of 10

Draw loops around set of 10 blocks. Redraw the blocks as set of ten. Write the number.

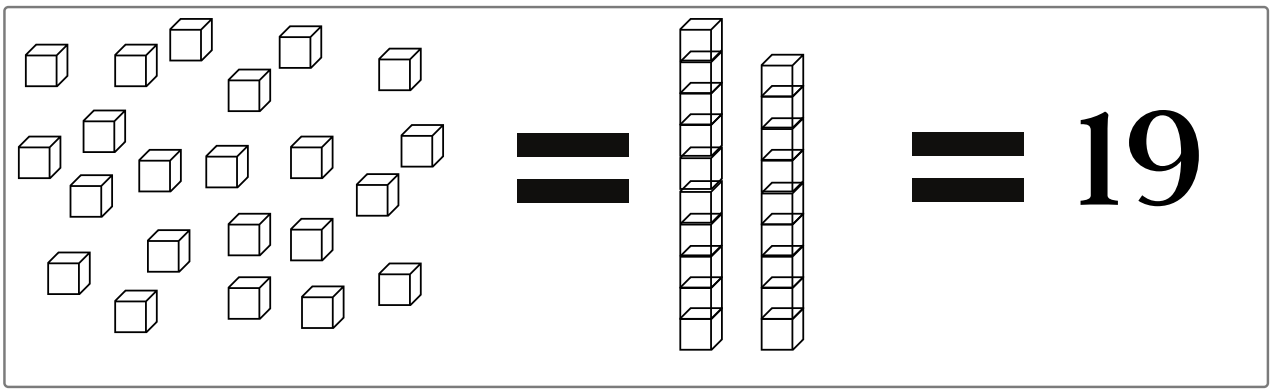

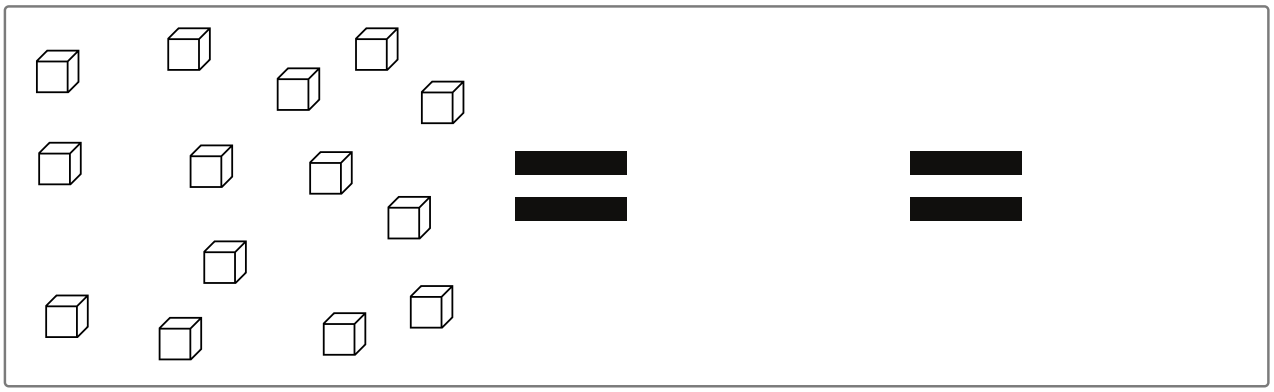

KIDPID.COM

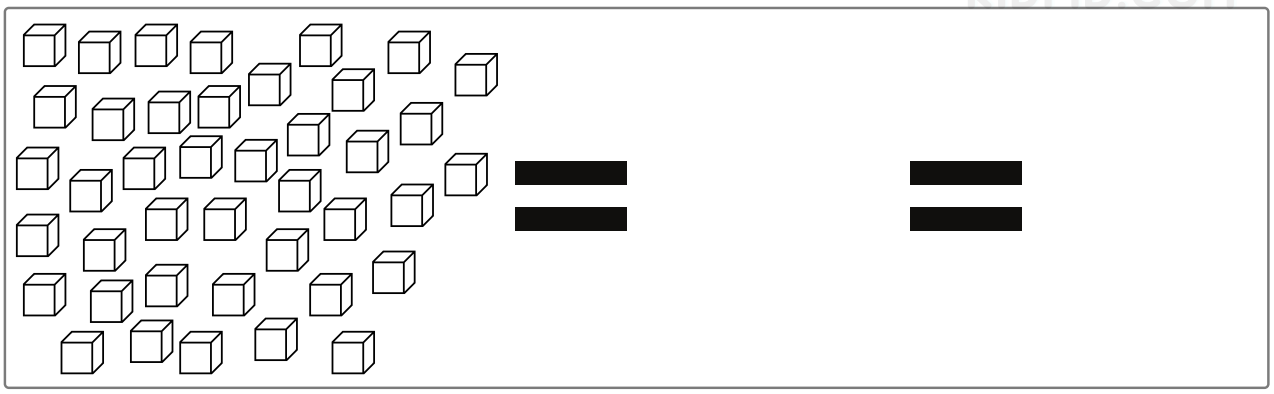

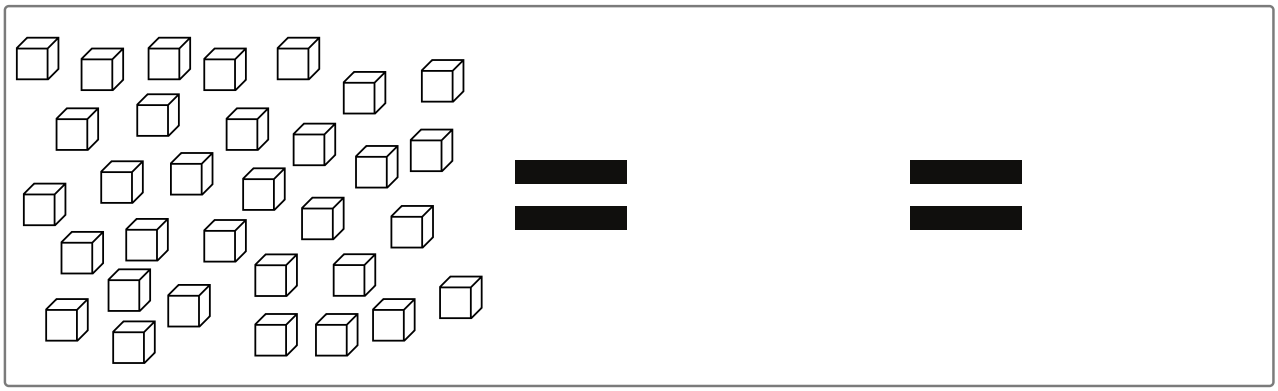

For personal and educational use only.
Copyright © K4 Media & Technologies LLP

Name:

Section:

Date:

Teacher:

Creating Group of 10

Draw loops around set of 10 blocks. Redraw the blocks as set of ten. Write the number.

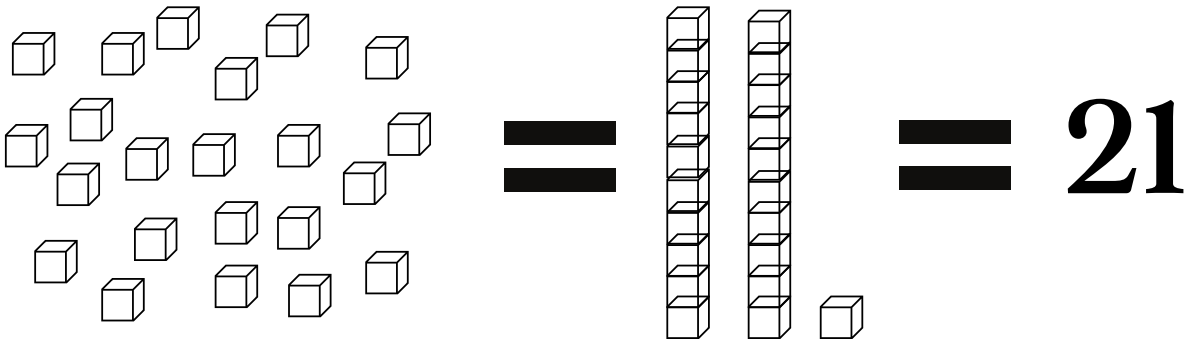

= = 21

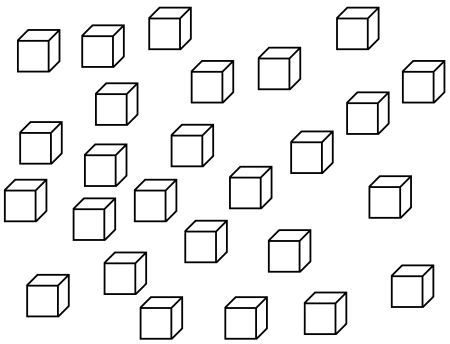

= =

KIDPID.COM

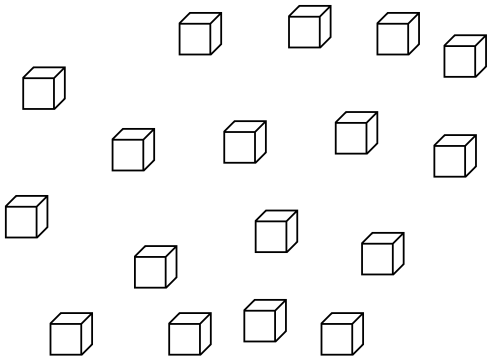

= =

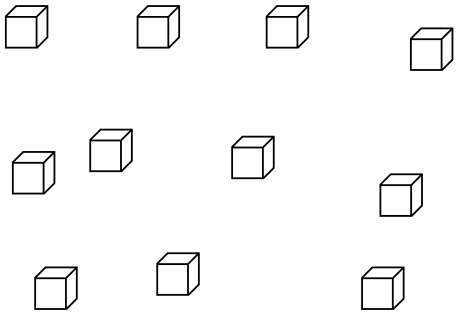

= =

For personal and educational use only.
Copyright © K4 Media & Technologies LLP

Name:

Section:

Date:

Teacher:

Creating Group of 10

Draw loops around set of 10 blocks. Redraw the blocks as set of ten. Write the number.

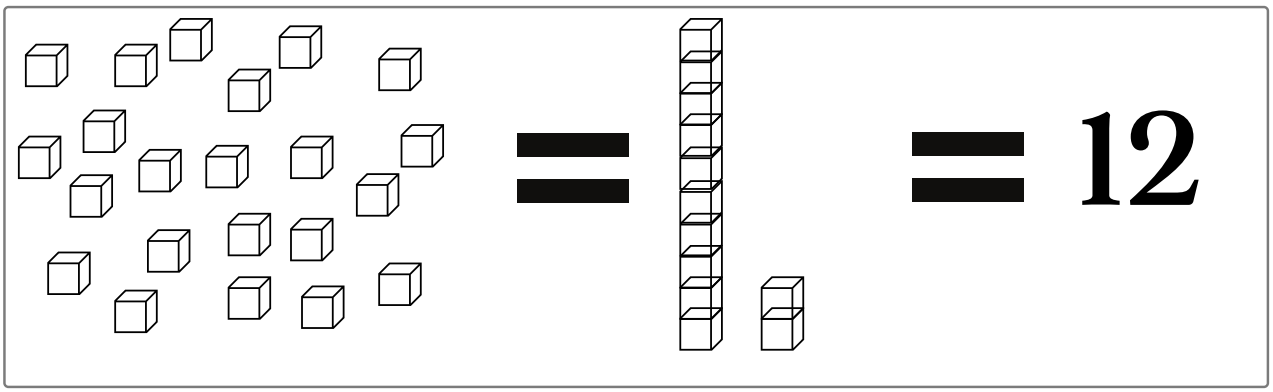

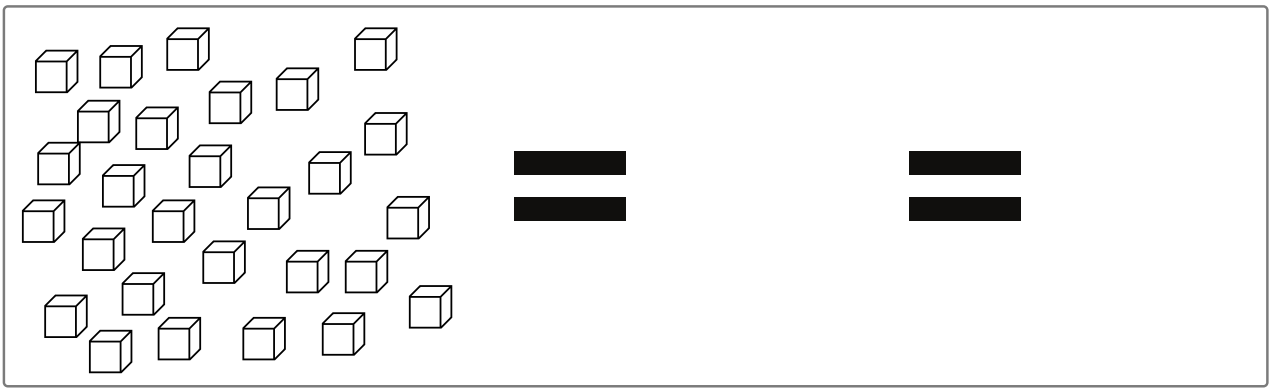

KIDPID.COM

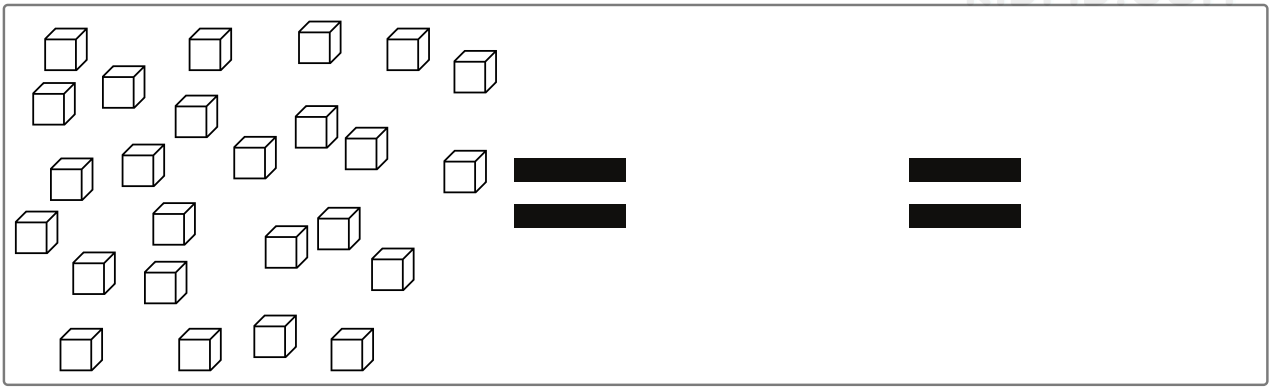

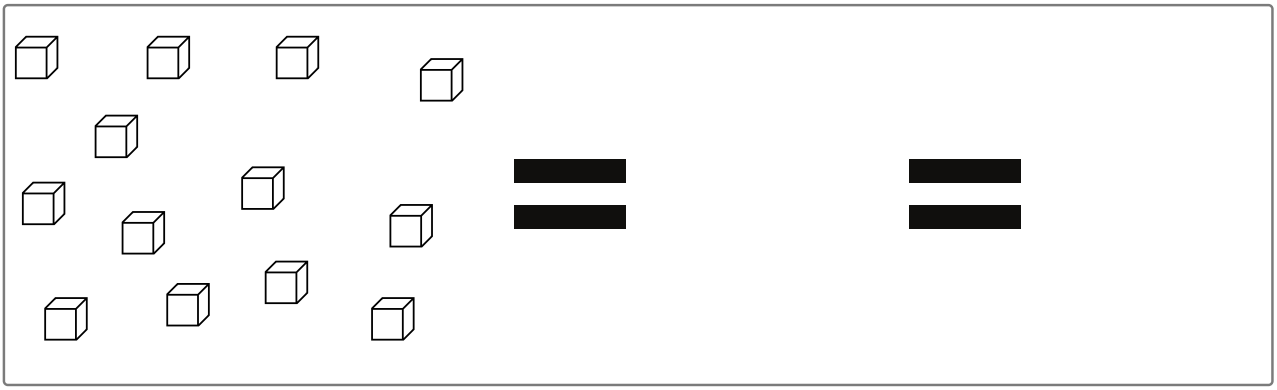

For personal and educational use only.
Copyright © K4 Media & Technologies LLP